Hudební výchova pro 1. stupeň ZŠ

1.třída, doporučený věk: 6-7 let

1.

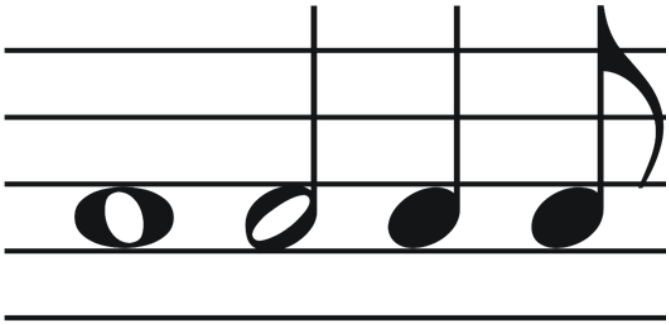

Najdi notu půlovou:

2.

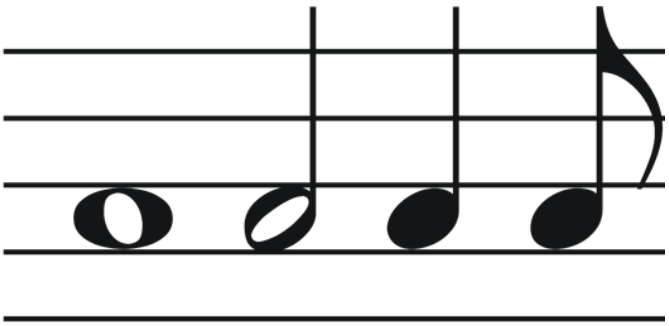

Najdi notu osminovou:

3.

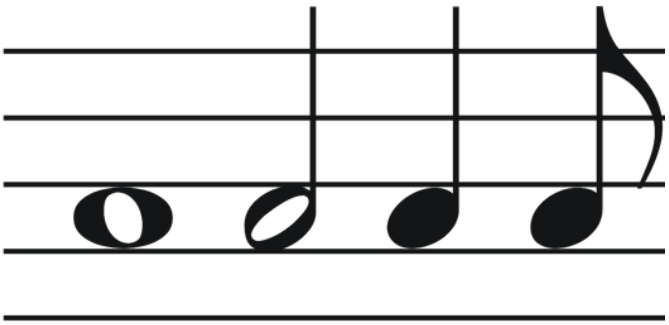

Najdi notu celou:

4.

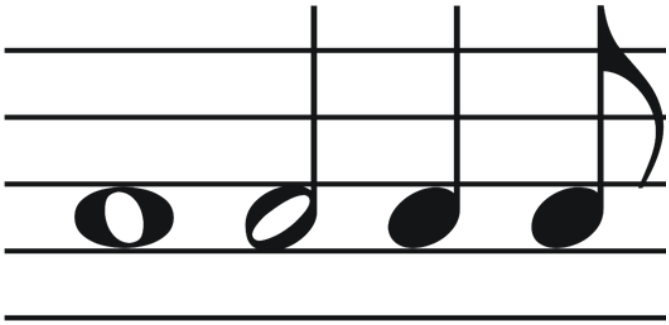

Najdi notu čtvrťovou:

5. Nakresli nejvtipnější noty na světě:

Správné řešení:

1. 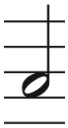

2. 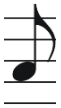

3. 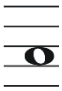

4. 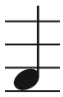

5.

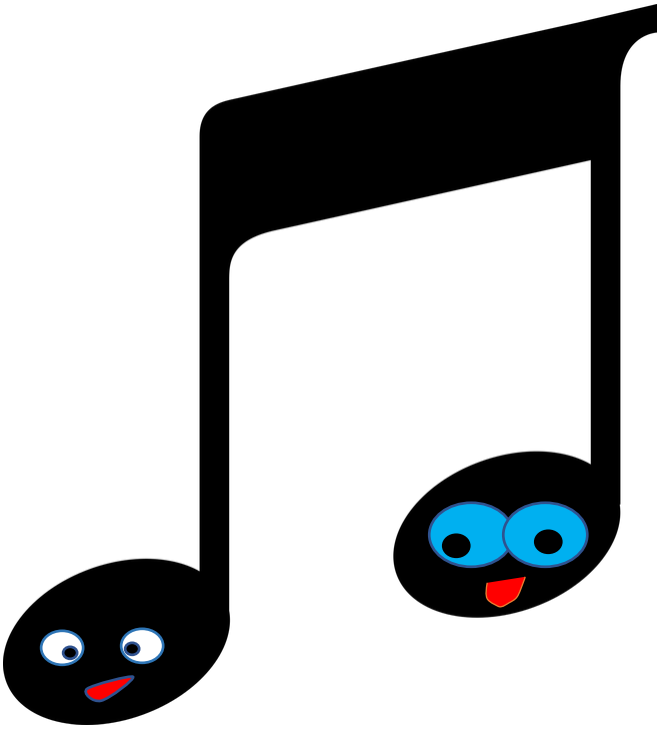